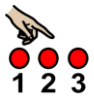

Count

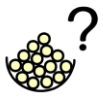

'How Many?'

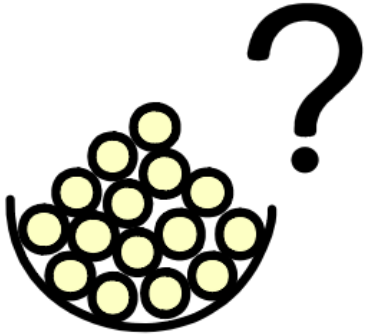

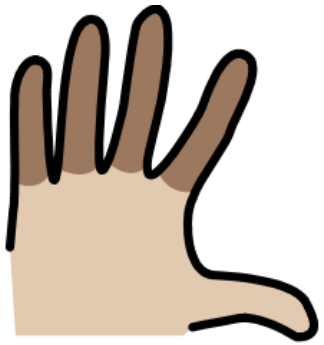

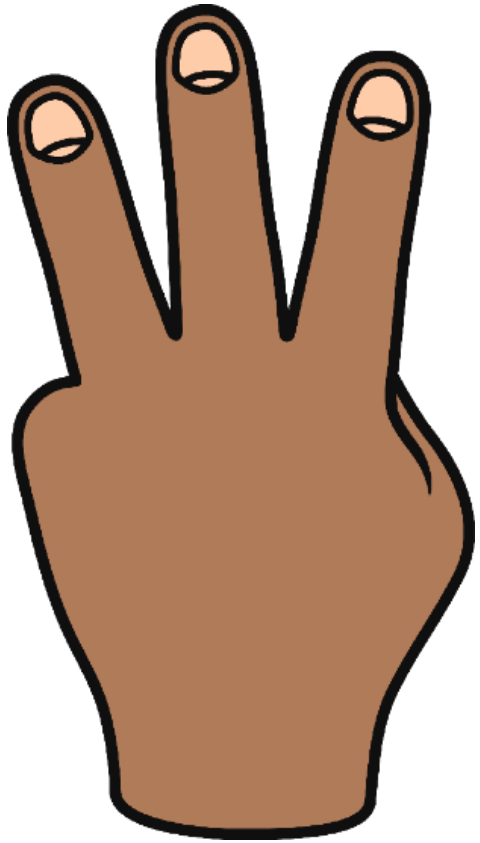

How many fingers?

2

3

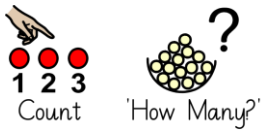

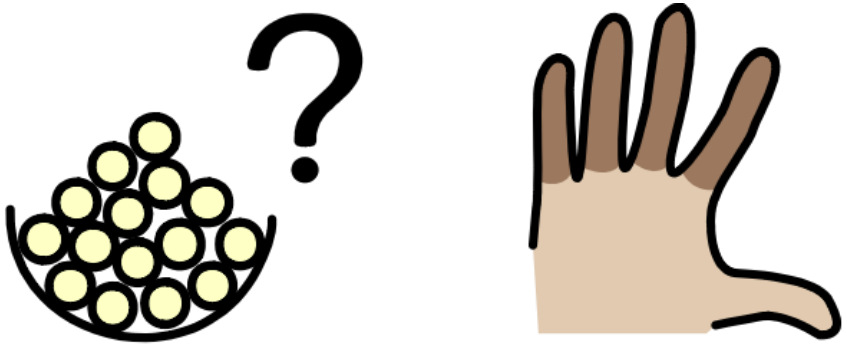

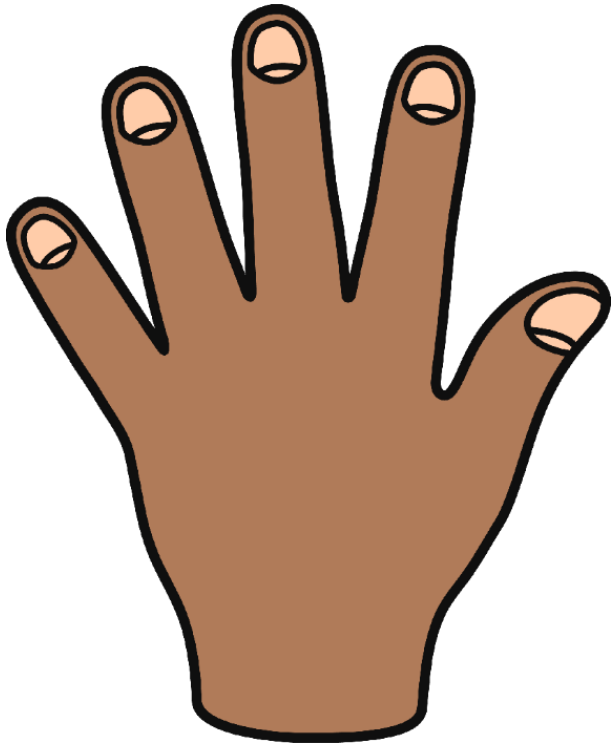

How many fingers?

3

5

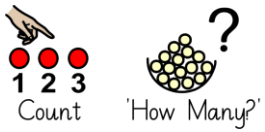

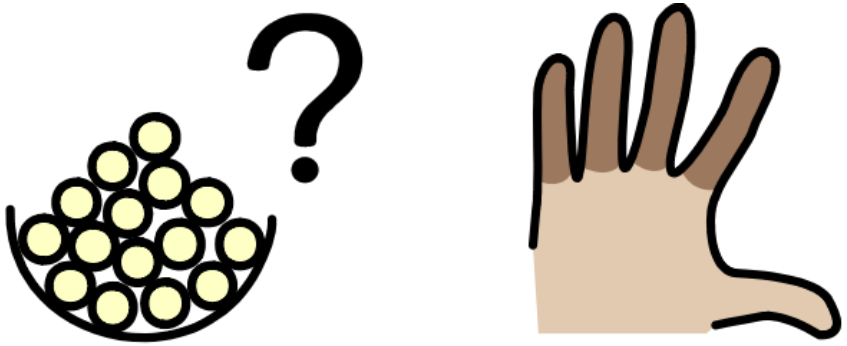

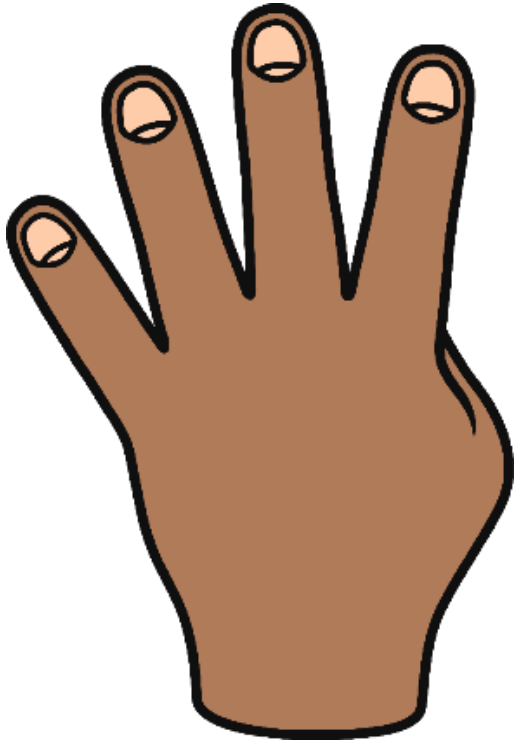

How many fingers?

4

5

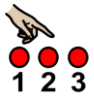

Count

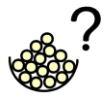

'How Many?'

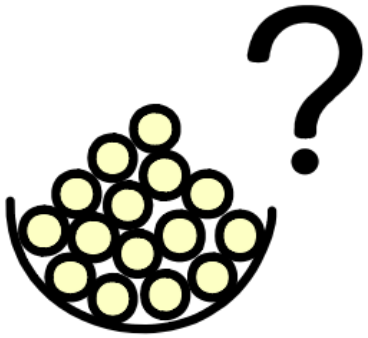

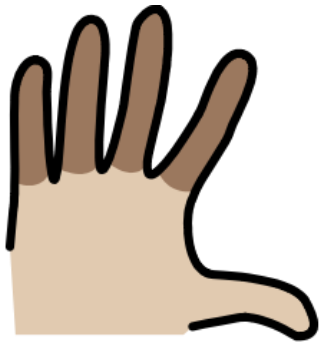

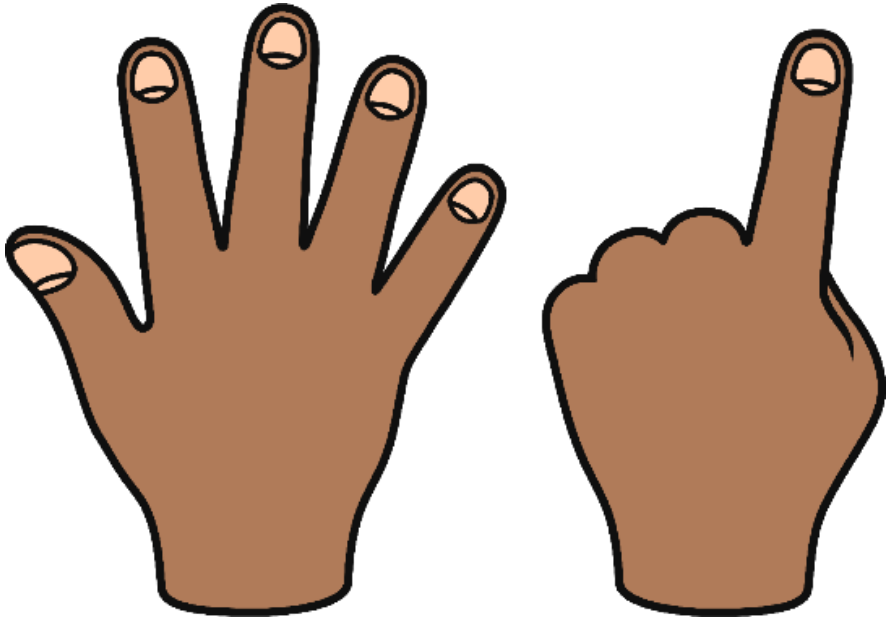

How many fingers?

7

6

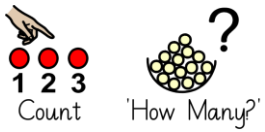

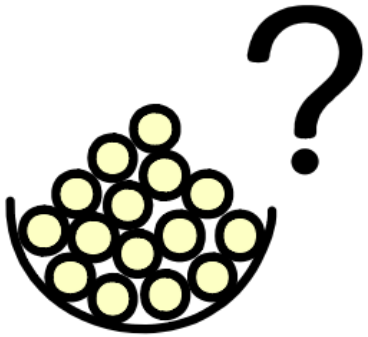

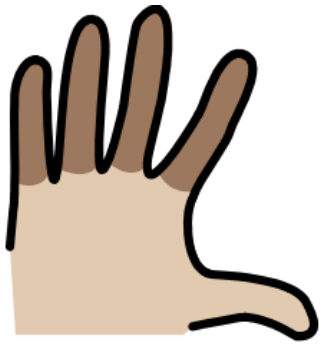

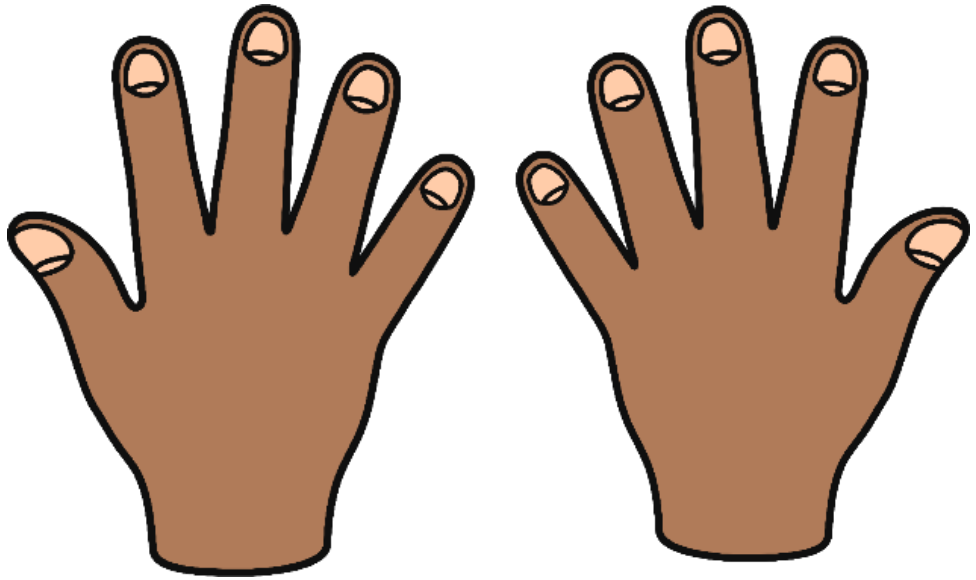

How many fingers?

10

9