Friday – 5 past and 10 past

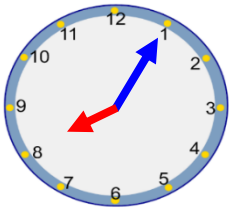

When the minute hand (longer hand) is pointing to the 1 it means 5 past.
When the minute hand is pointing to the 2 it means 10 past.
At 5 past and 10 past the hour hand (shorter hand) will be just past the hour.

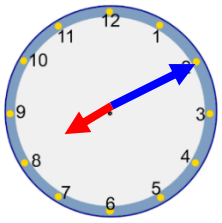

5 past

Minute hand is on the 1.
Hour hand is just past the 8.
The time is 5 past 8.

Ten past

Minute hand is on the 2.
Hour hand is just past the 8.
The time is ten past 8.

1.

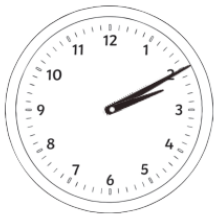

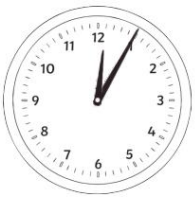

Can you complete the sentences?

The minute hand is on the _____.
The hour hand is just past the _____.
The time is _____.

The minute hand is on the _____.
The hour hand is just past the _____.
The time is _____.

2.

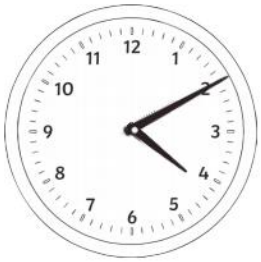

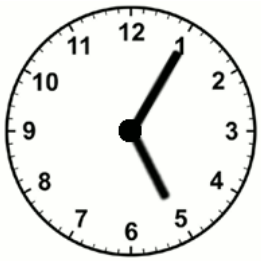

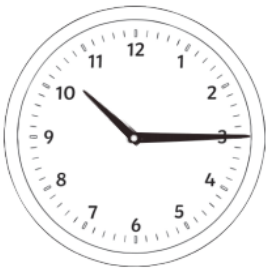

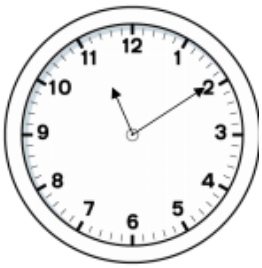

What times are these clocks showing?

3.

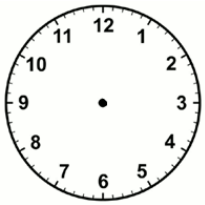

Can you draw a clock in your book showing the time 5 past 6?

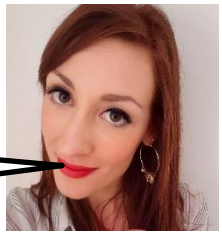

What is Miss Ellison-Smith's mistake?

To show 5 past the minute hand must be on the 5.