Monday – 2 step questions

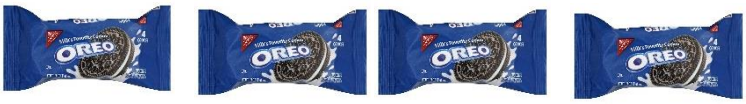

Example:

I have 4 packs of oreos with 5 oreos in each pack.
I then eat 2.

4 x 5 = 20

20 – 2 = 18

How many oreos do I have left? 18 oreos left

1.

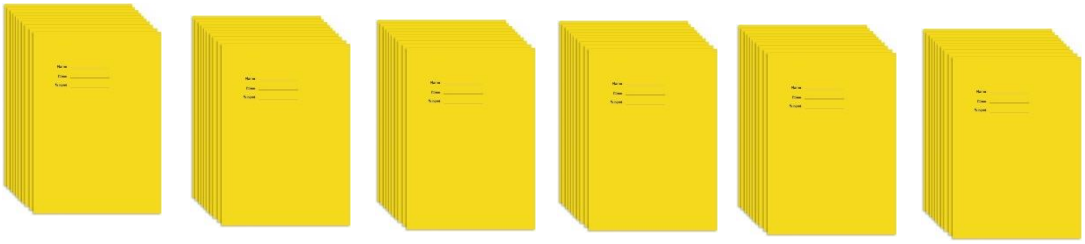

Miss Ellison-Smith has 6 piles of books. Each pile has 10 books in.
   She then loses 3 books.

How many books does she have left? ____ books

2.

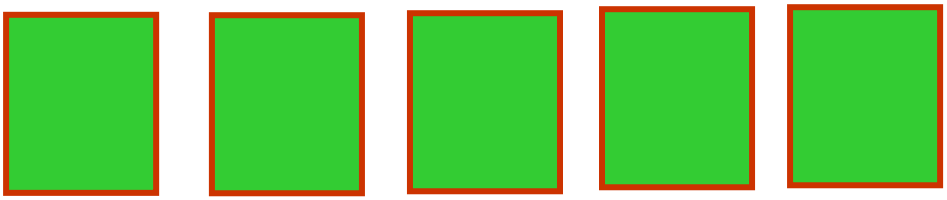

A farmer shares 30 of his cows into 5 fields

He then add 1 more cow to each field. How many cows are in each field? ____ cows

3.

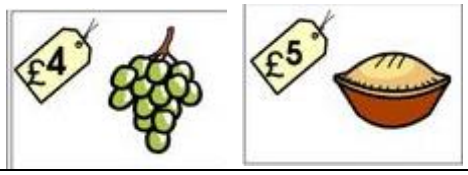

I go to the shop and buys 2 bunches of grapes and 3 pies.
   How much money do I spend altogether? £_____

4.

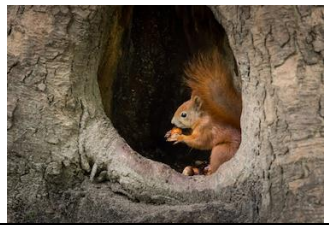

A squirrel has 48 nuts but eats 8 of them.
   He then puts 10 nuts in each hole.

   How many holes does he need? _____ holes

5.

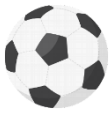

Mr Rosetti has 9 footballs. He then finds 5 more.
   He shares all the footballs between 2 children.

   How many footballs do they get each? _____ footballes