Ten-Frame Number Representation and Formation 21 to 30 Activity

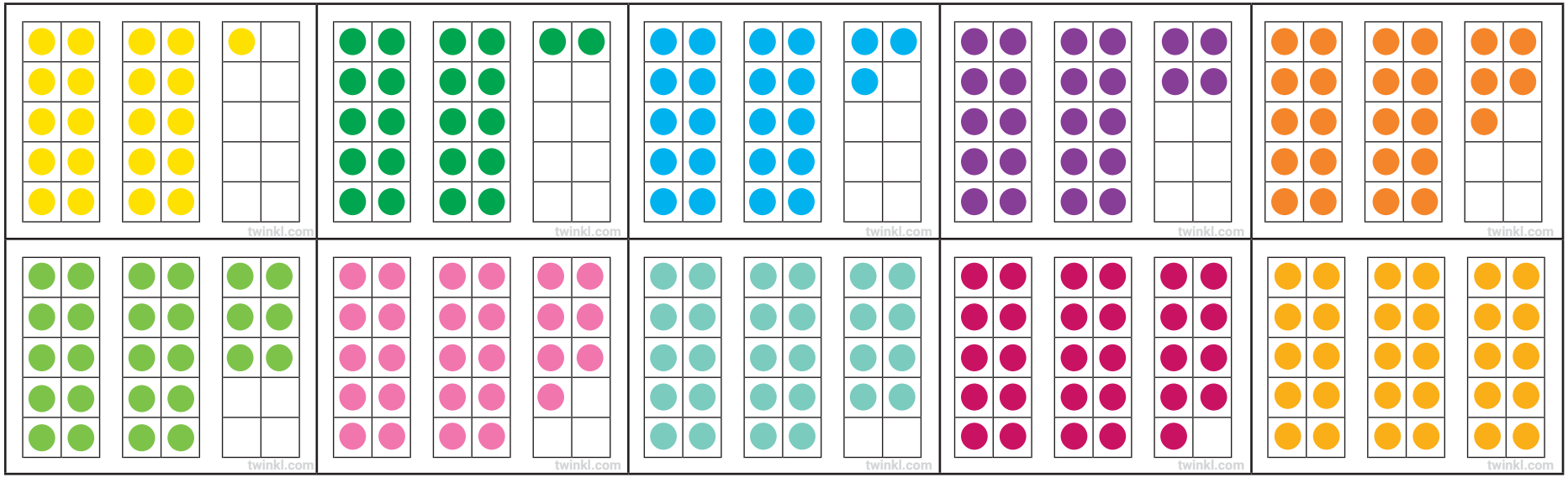

Practise forming the numerals 21 to 30. Then, find the ten-frame picture which represents the number and match it to the numeral.

21	22	23	24	25
26	27	28	29	30

twinkl.com